Elevations & Isometric Grids Homework

1) Draw the plan and elevations of the shape

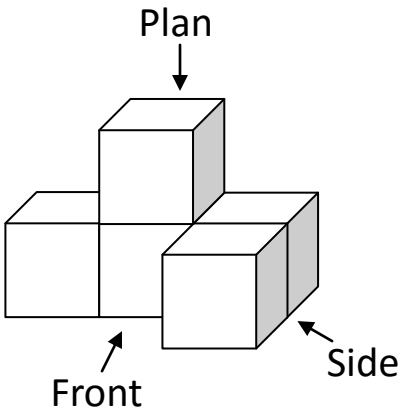

Plan

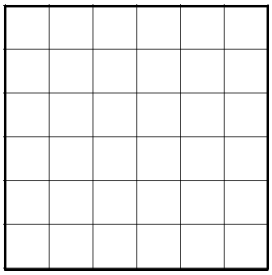

Front

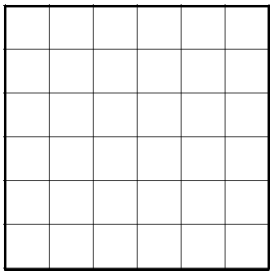

Side

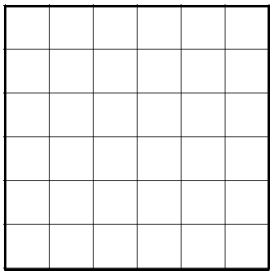

2) Draw the shape on the isometric paper

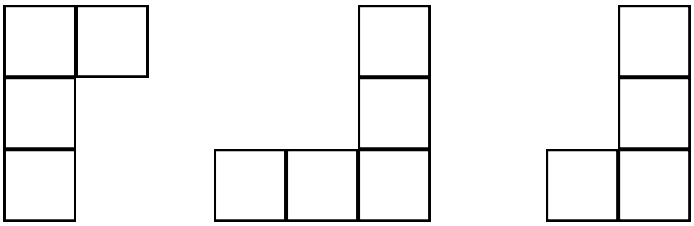

Plan Side Front

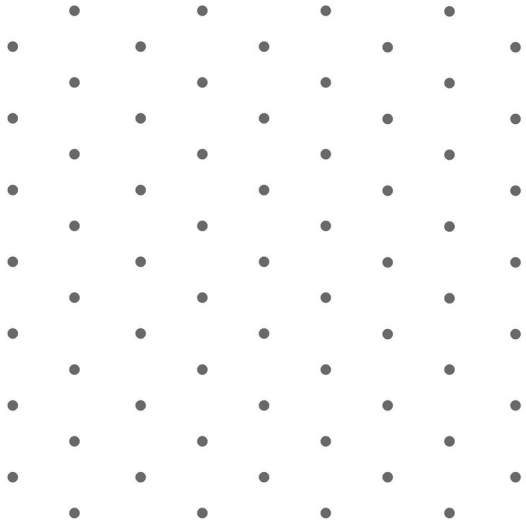

Copyright © 2021: www.mathscloud.co.uk

Mark:	Grade:
I did well at:	To Improve I need to:

Try: