Area Of Triangles Homework

1) Find the area of the triangles

a)

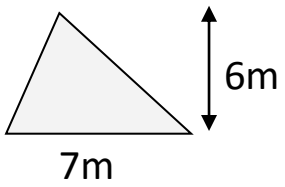

b)

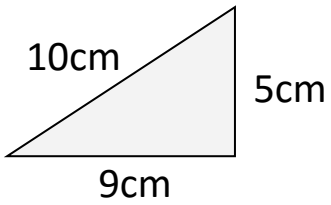

2) Find missing side x of the triangle

a)

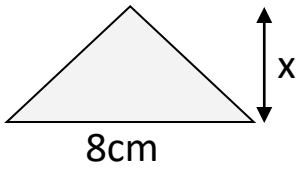

Area = $24cm^2$

b)

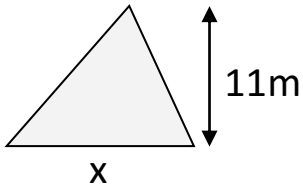

Area = $49.5m^2$

3)

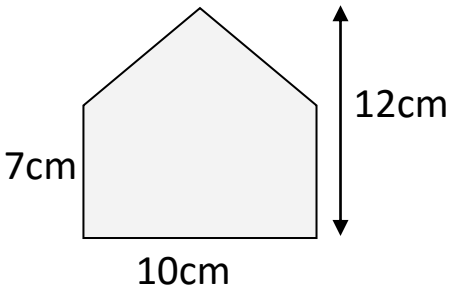

Calculate the area of the compound shape:

Area = _____

4)

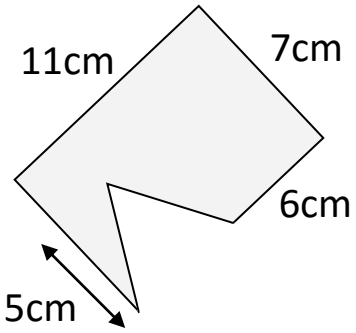

Calculate the area of the compound shape:

Area = _____

Copyright © 2021: www.mathscloud.co.uk

Mark:	Grade:
I did well at:	To Improve I need to:

Try: