Area Of Parallelograms & Trapeziums Homework

1) Find the area of the parallelograms

a)

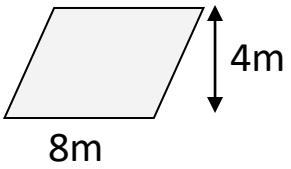

b)

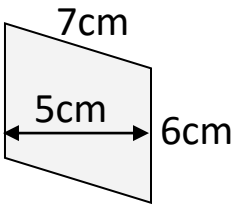

2) Find the area of the trapeziums

a)

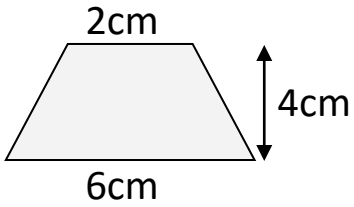

b)

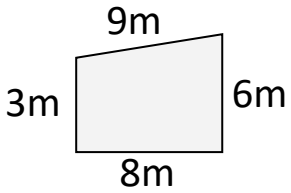

3) Find the length of the side marked x

a)

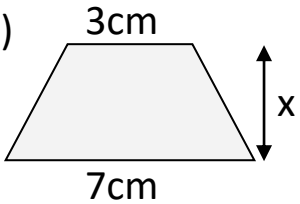

Area = $20cm^2$

b)

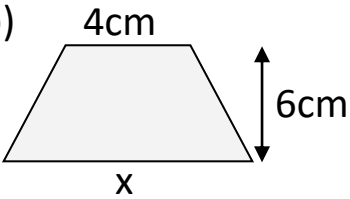

Area = $42cm^2$

4)

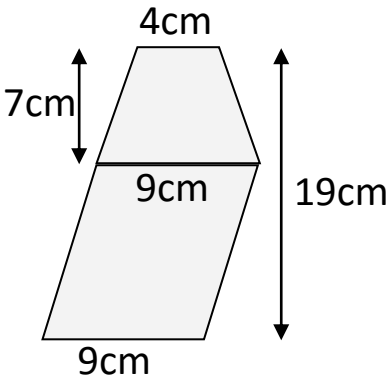

Calculate the area of the compound shape:

Area = _____

Copyright © 2021: www.mathscloud.co.uk

Mark:	Grade:
I did well at:	To Improve I need to:

Try: