Plotting Quadratic Graphs Homework

1a)

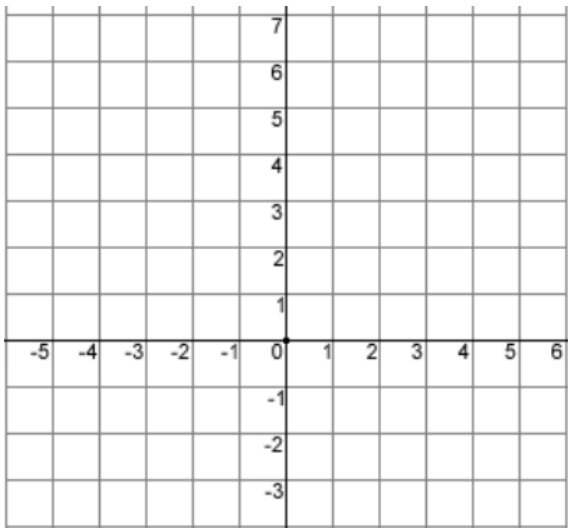

Plot the graph $y = x^2 + 2x - 1$

x						
y						

b) Use the graph to approximate the solution to $x^2 + 2x - 1 = 0$

2)

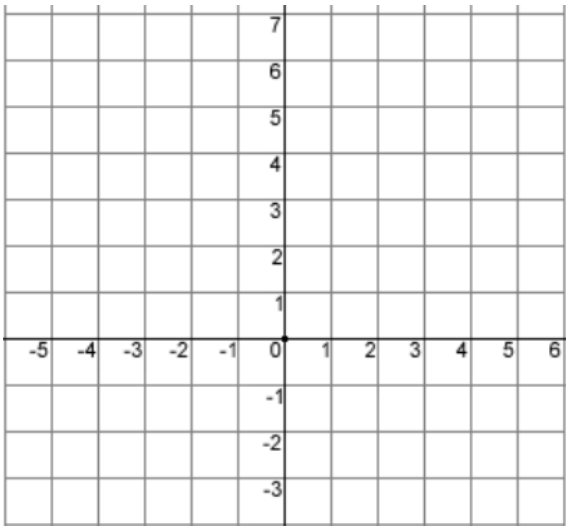

Plot the graph $y = x^2 - 3x - 1$

x						
y						

b) Use the graph to approximate the solution to $x^2 - 3x + 4 = x$

Copyright © 2021: www.mathscloud.co.uk

Mark:	Grade:
I did well at:	To Improve I need to:

Try: